

4.1 Constructions Continued: Perpendicular and Parallel Lines

Directions: Complete each construction using a compass and a straightedge only.

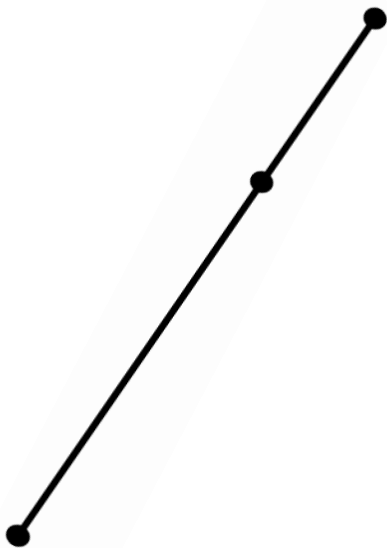
1) Construct a perpendicular bisector.

2) Construct a perpendicular bisector.

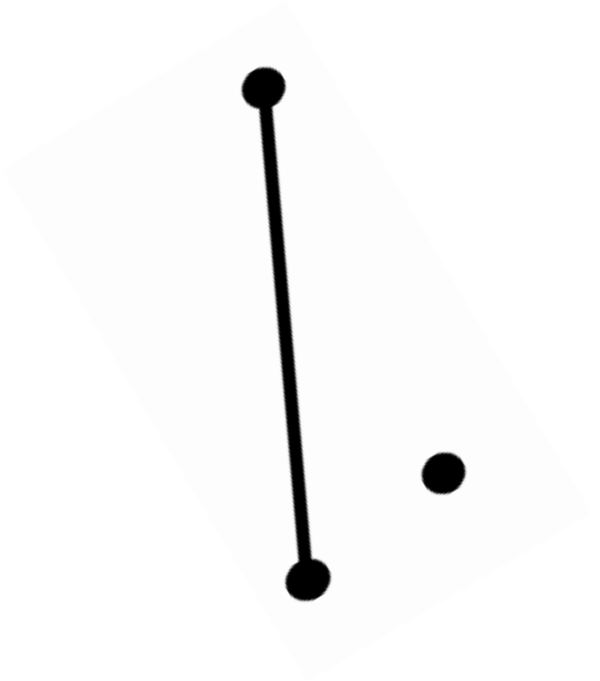


3) Construct a perpendicular to a line at a point on the line.


4) Construct a perpendicular to a line at a point on the line.



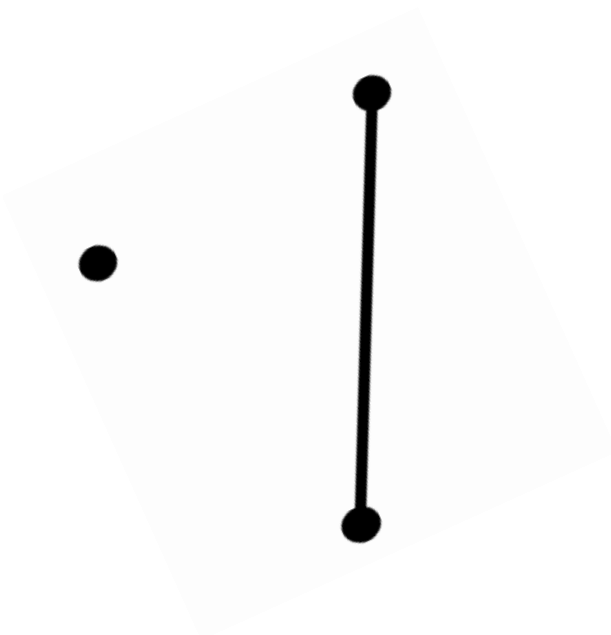
5) Construct a perpendicular to a line from an external point.



6) Construct a perpendicular to a line from an external point.



7) Construct a parallel line through the point.



8) Construct a parallel line through the point.

